Kent Fire & Rescue Service | together

Fire Safety I Spy

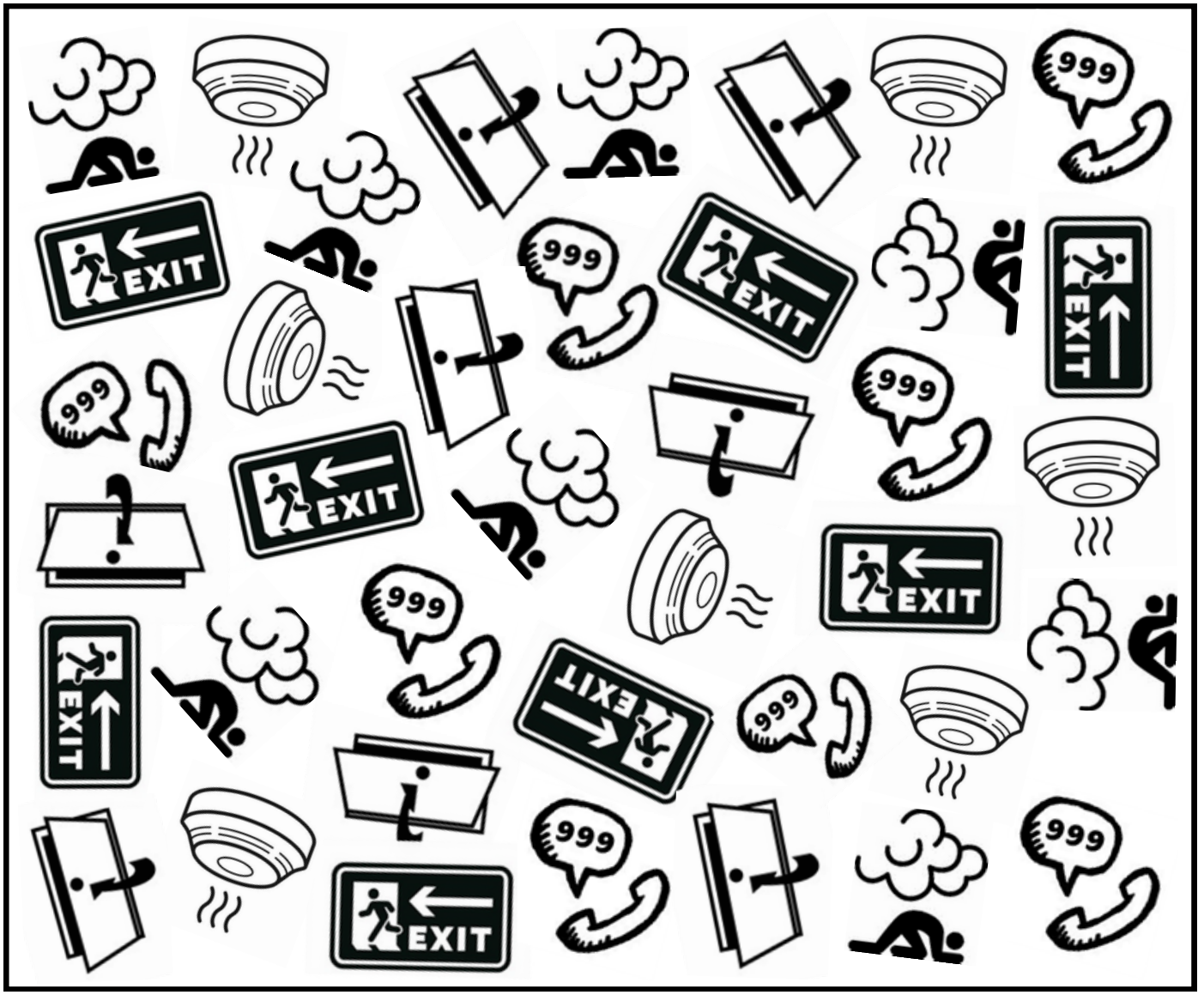

Work out the symbols from the clues below –
How many of each symbol are there?

Call this number in an emergency! ☐

Keep these shut at night! ☐

Practice your escape plan ☐

Stay low to avoid the smoke! ☐

You should test these weekly ☐

Kent Fire & Rescue Service | together

Fire Safety I Spy

Multiplication Madness

Now that you have counted all the symbols, work out the multiplication sums below!

1. 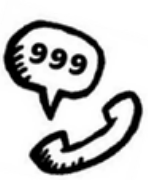

X 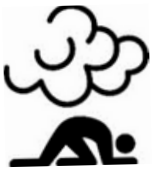 = _____

2. 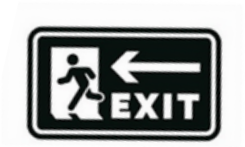

X 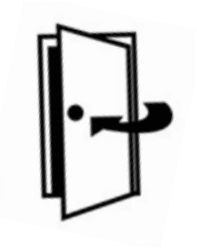 = _____

3. 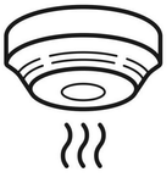
X 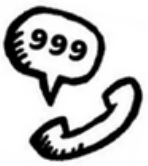

= _____

4. 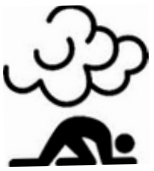
X 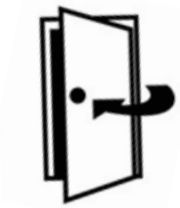 = _____

5. 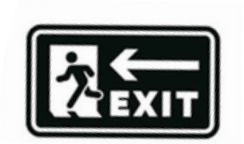

X 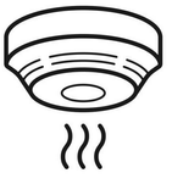 = _____

6. 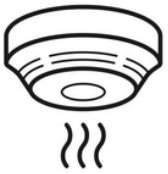
X 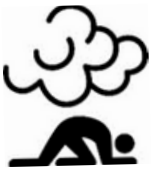 = _____

Kent Fire & Rescue Service | together

Fire Safety I Spy

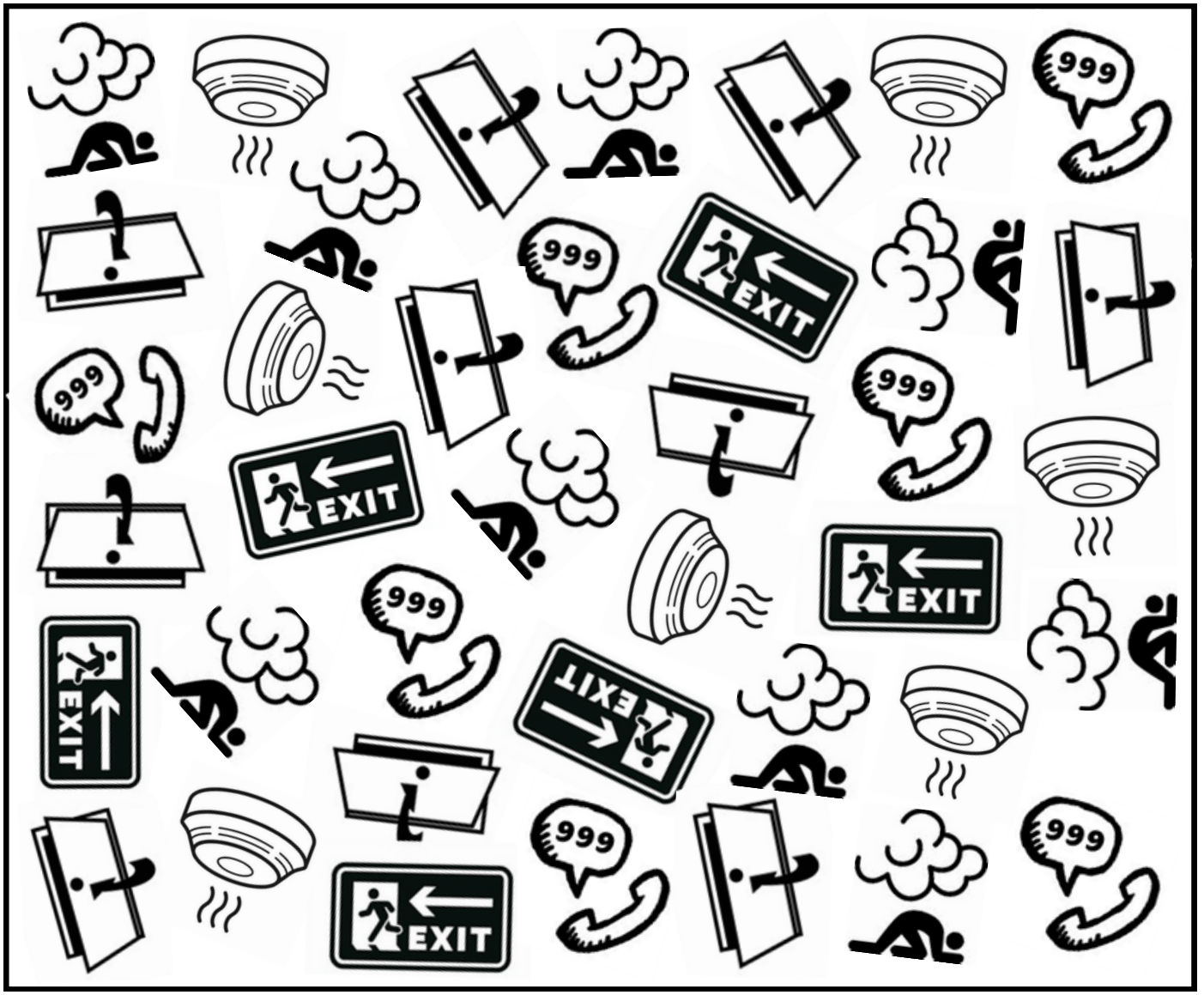

Answers

Call this number in an emergency!	7
Keep these shut at night!	10
Practice your escape plan	9
Stay low to avoid the smoke!	6
You should test these weekly	7

Kent Fire & Rescue Service | together

Fire Safety I Spy

Multiplication Madness

Answers

1. 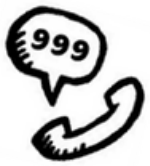

X 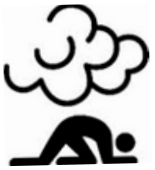 = 63

2. 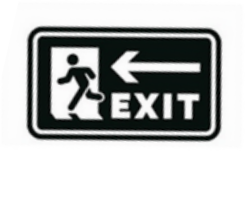

X 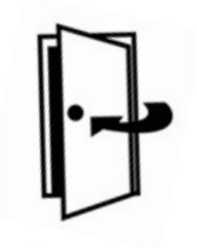 = 60

3. 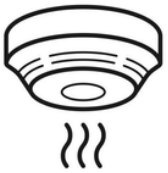
X 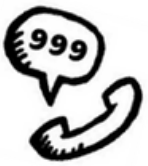

= 49

4. 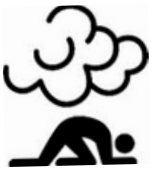
X 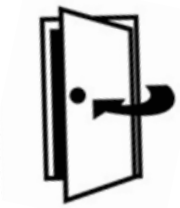 = 90

5. 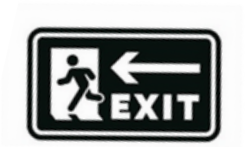

X 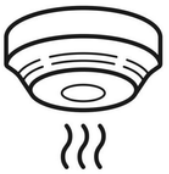 = 42

6. 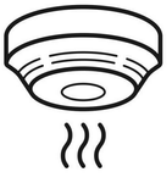
X 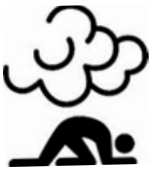 = 63